READ CLOCKS

KS1 – 2002 Paper

1.

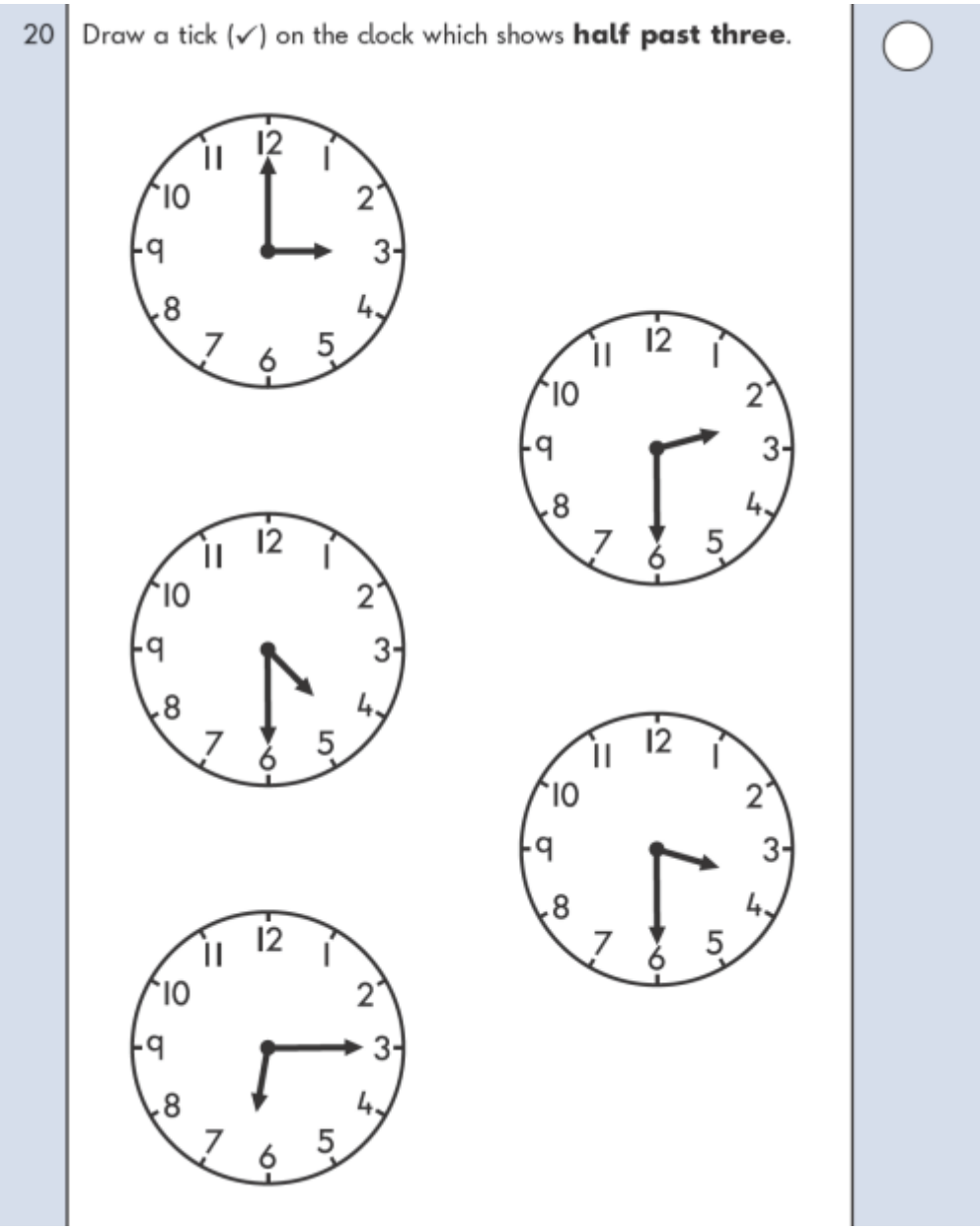

KS1 – 2004 Paper 1

2.

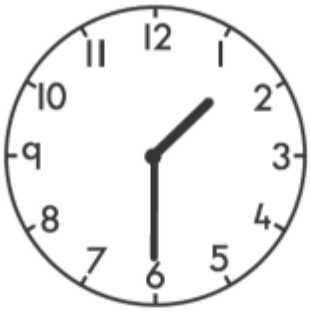

21 Look at this clock.

What time will the clock show **two hours later**?

Tick (✓) it.

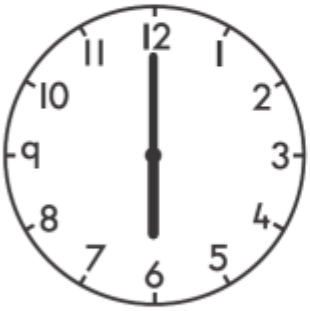

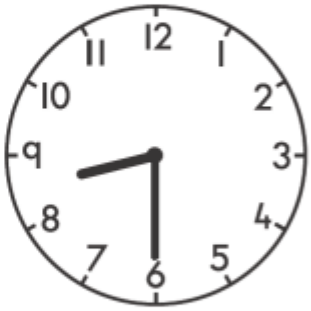

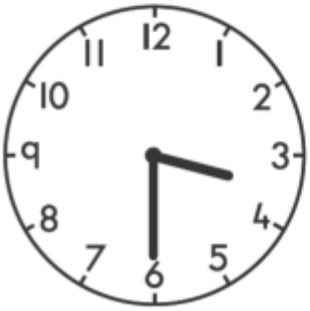

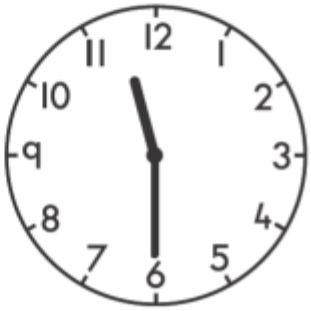

KS1 – 2005 Paper 1

3.

15 One clock shows a time between **3 o'clock** and **5 o'clock** in the same afternoon.

Tick (✓) it.

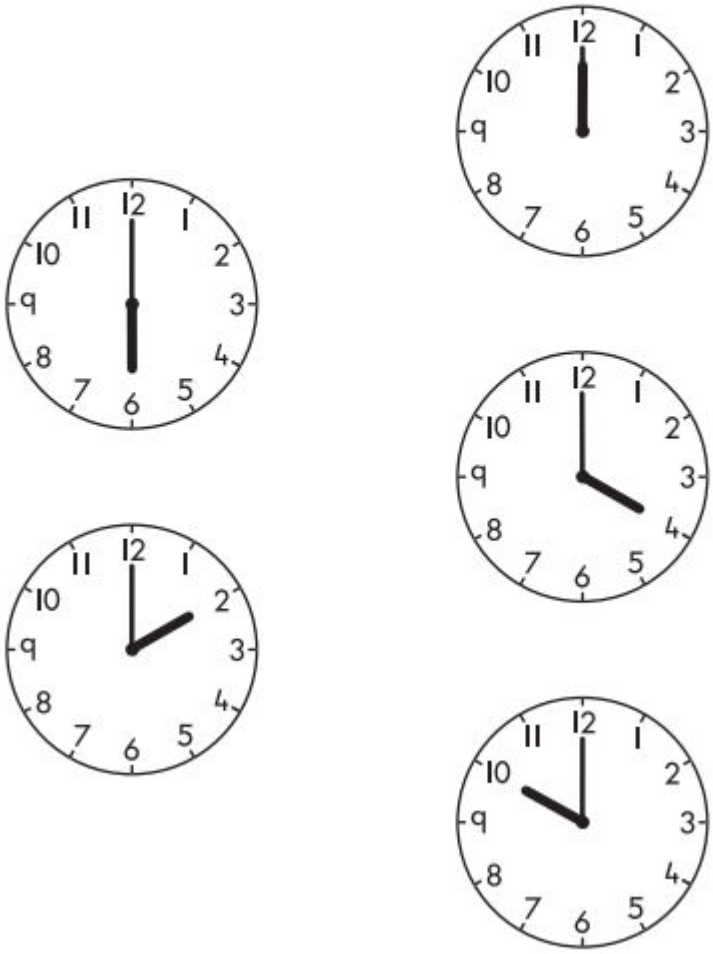

KS1 – 2016 Paper - Reasoning

4.

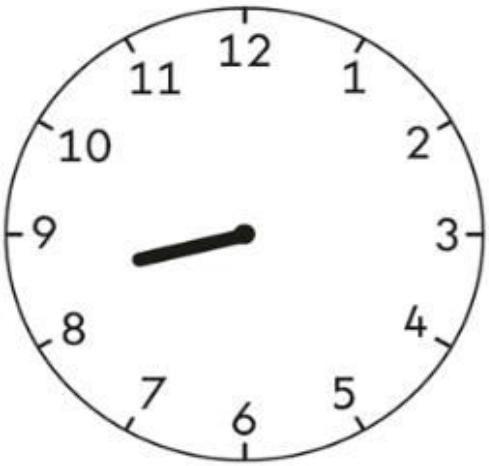

25 Draw the minute hand on the clock to show **twenty-five past eight**.

KS1 – 2016 Paper – Reasoning (Second)

5.

31 Tick the clock face that shows **ten past twelve**.

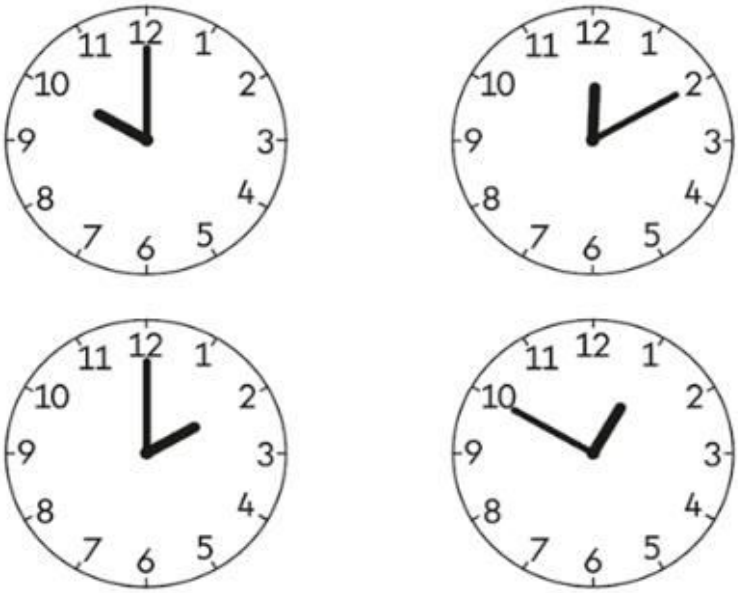

1 mark

KS1 – 2017 Paper – Reasoning

6.

11

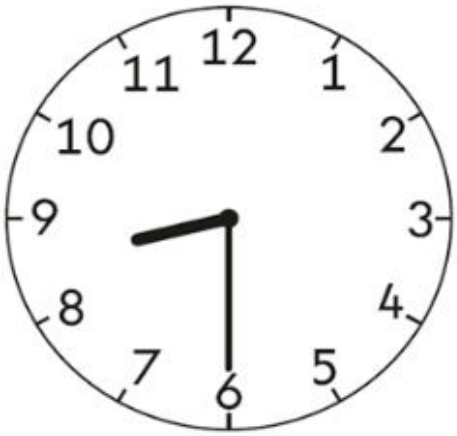

What time does the clock show?

Tick the correct box.

twenty to 6	half past 9
half past 8	quarter to 6

1 mark

KS1 – 2019 Paper – Reasoning

7.

17 Match each clock to the time it shows.

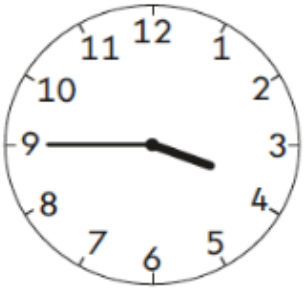

twenty-five past four

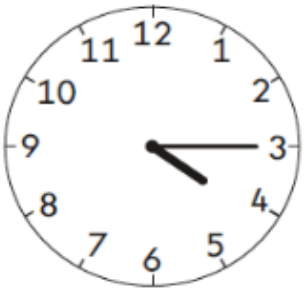

quarter to four

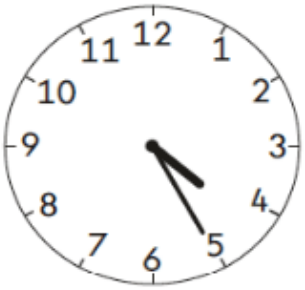

quarter past four

1 mark